Untersuchen verschiedener Blickwinkel

Aufgabe 1

Wo standen Tim und Tina, als sie das Foto gemacht haben?
Kreuze die Stelle auf dem Stadtplan an.

a)

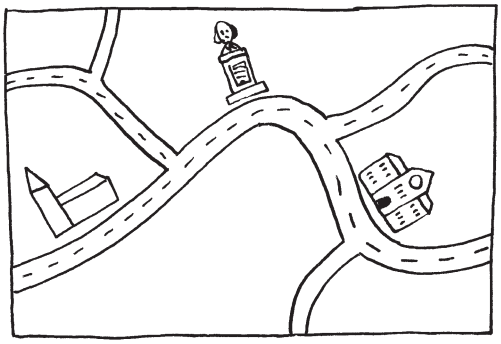

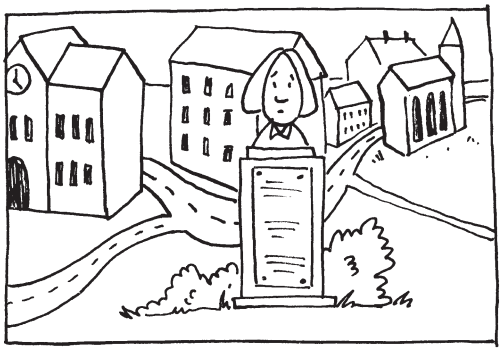

b)

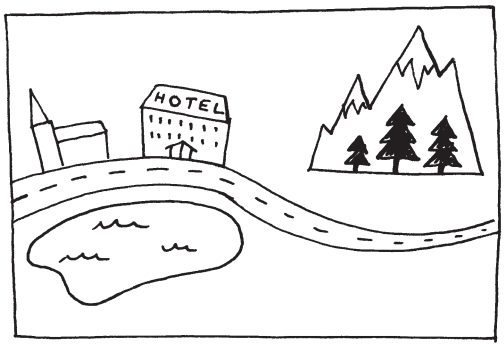

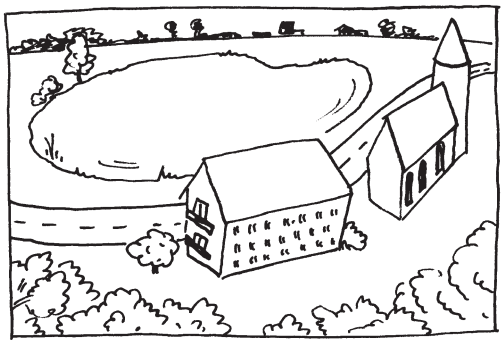

Aufgabe 2

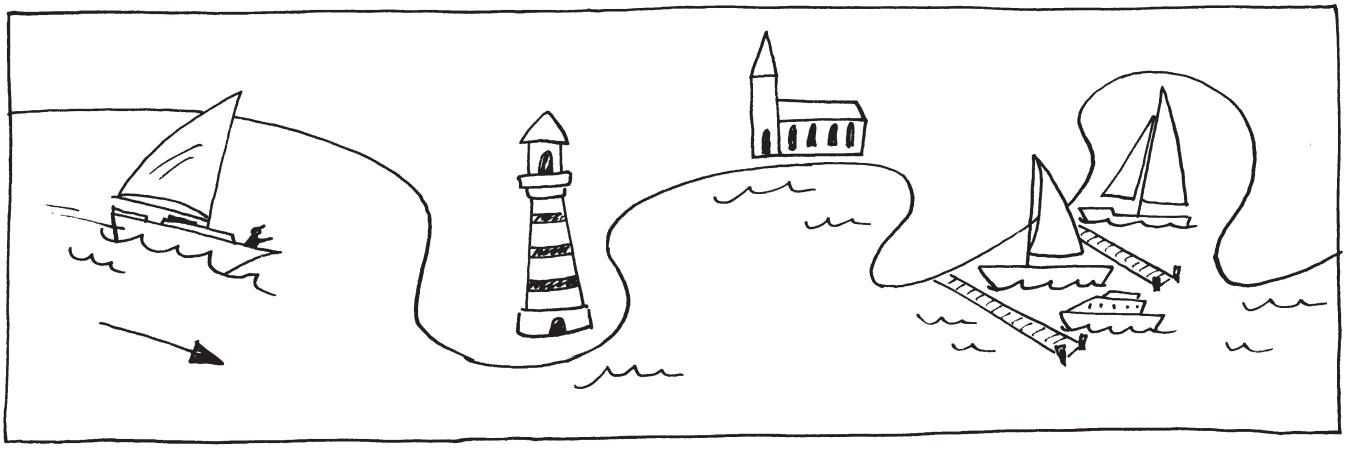

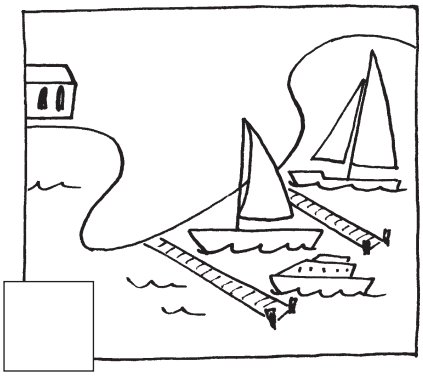

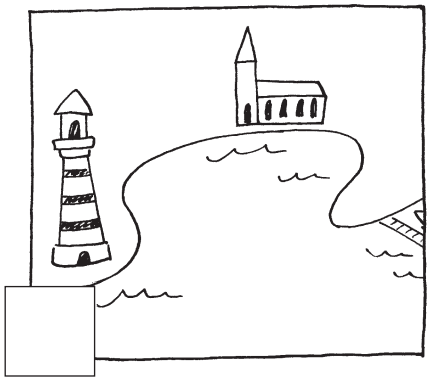

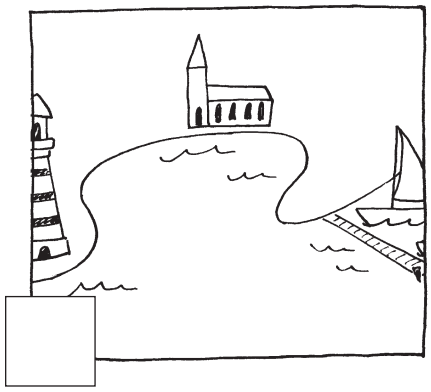

Ordne die Fotos in der Reihenfolge, in der sie geknipst wurden. Nummeriere die Fotos.

© Persen Verlag

Spiegeln in der Vorstellung 2

Aufgabe 1

Kontrolliere, ob die Figuren wirklich achsensymmetrisch sind.
Streiche die falschen Bilder durch.

a) 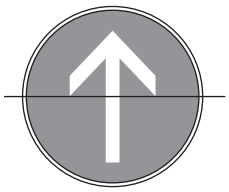

b) 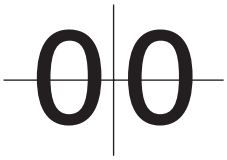

c) 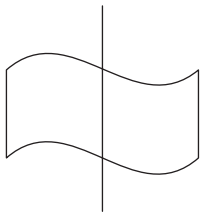

d) 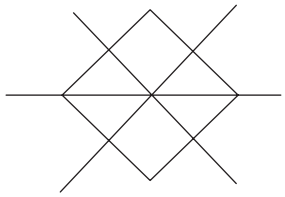

e) 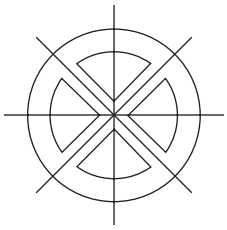

f) 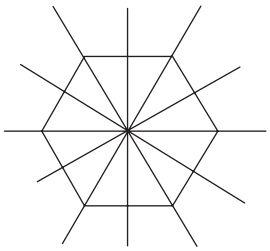

g) 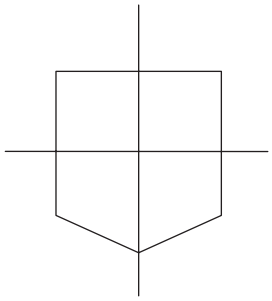

h) 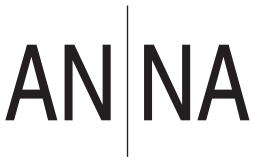

Aufgabe 2

Denke dir eine Figur aus mit …

a) … einer Spiegelachse.

b) … zwei Spiegelachsen.

c) … drei Spiegelachsen.

d) … vier Spiegelachsen.

© Persen Verlag

Trainieren des visuellen Gedächtnisses 1

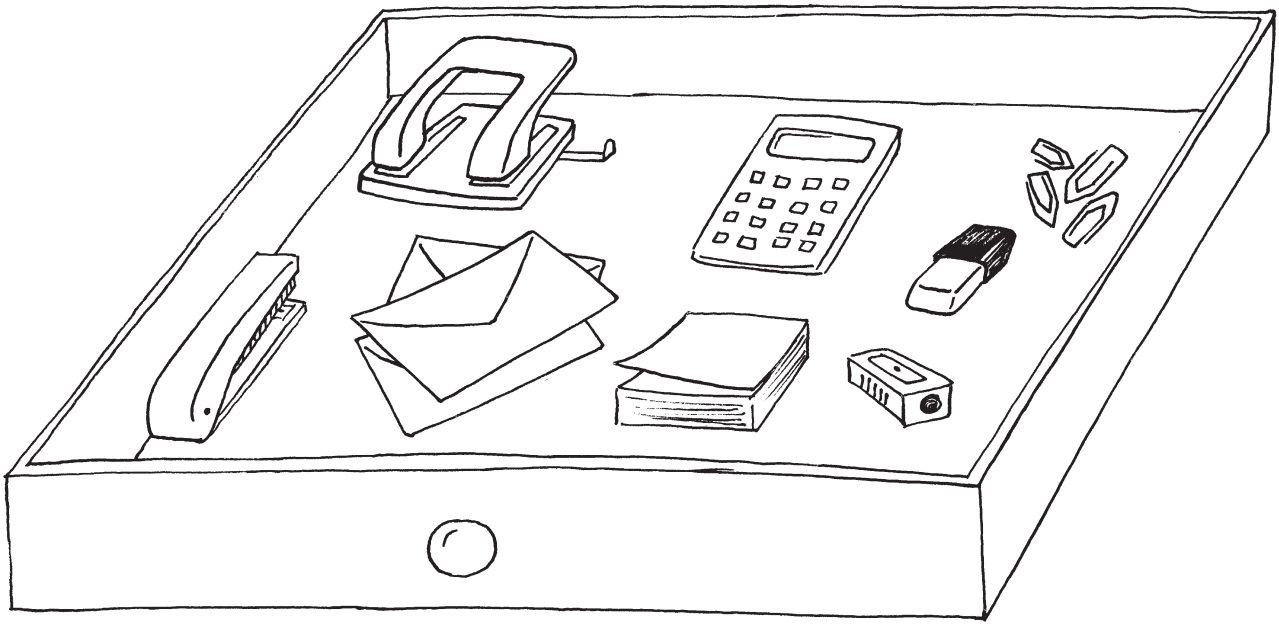

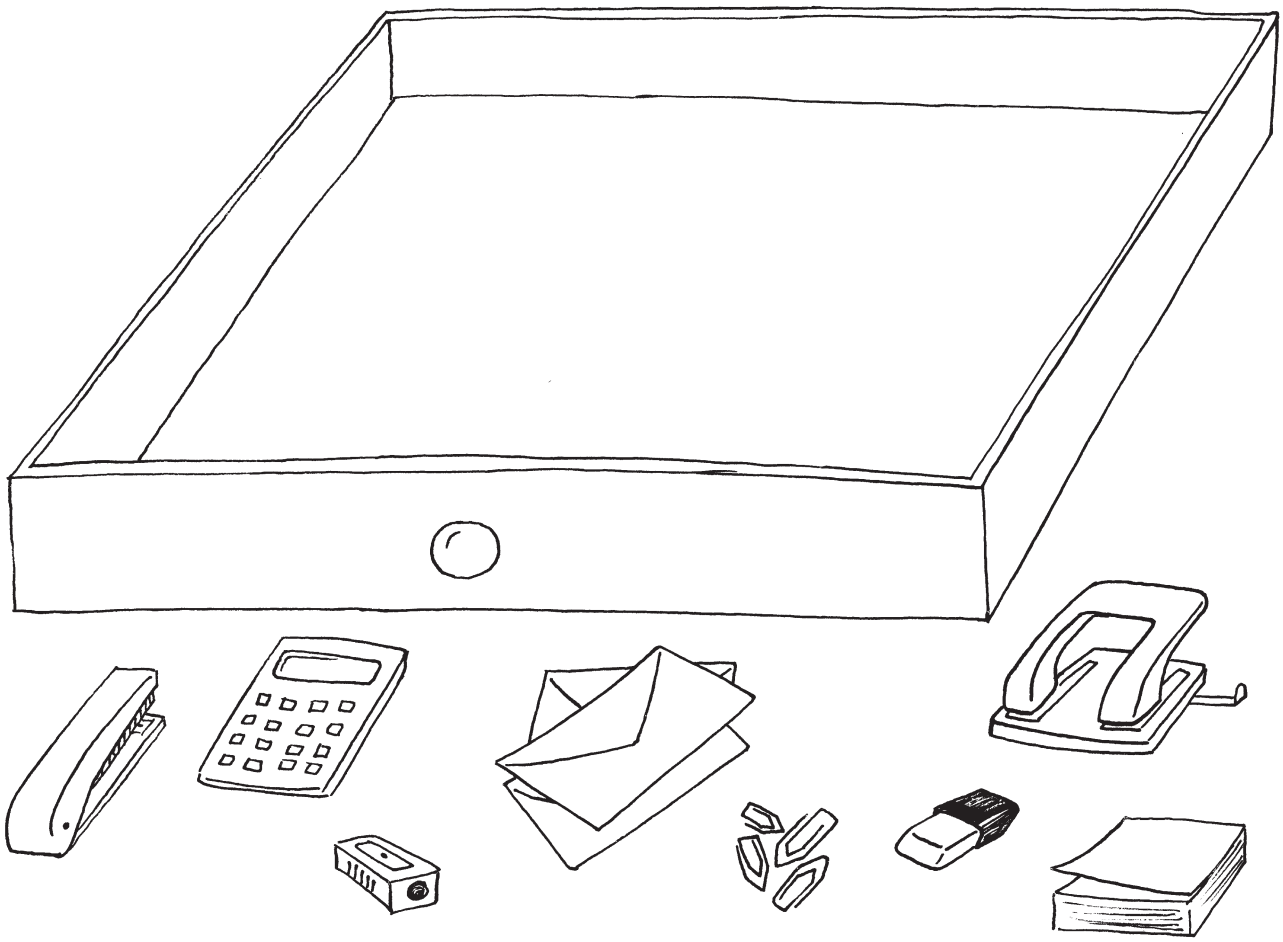

Aufgabe

Merke dir die Position der Gegenstände. Verdecke dann die obere Schublade. Schreibe oder zeichne nun die Gegenstände in die untere Schublade an die Stelle, an die sie gehören.

Sabine Müller: Kopfgeometrie
© Persen Verlag